FCI AG III

Memory Based Paper
7th Jan 2023 Shift 2

AEC PLUS
POWERED BY
Advance Engineering Classes

100 Questions

Que. 1 **Read the passage given below and then answer the given questions. Some words may be highlighted for your attention. Read carefully.**

Marina was extremely afraid of the dark. When the lights went out, everything and every shadow appeared to her as the most **terrible** of monsters. Her parents explained to her, every day and with great patience, that these things were not monsters. Marina understood her parents, but she could not stop feeling an awful fear whenever it was dark.

One day her Aunt Valerie came to visit. Valerie was an incredible woman. She was famous for her courage, and for having gone on many journeys of adventure, some of which had been made into books and movies. Marina wanted to **conquer** her fear of the dark, so she asked her Aunt how she became so brave, and whether she had ever been frightened.

"A great many times, Marina," answered her Aunt, "I remember when I was small and I was terribly afraid of the dark. I couldn't stay in the dark for even a moment".

Marina became very excited. How was it possible that someone so **courageous** could have been afraid of the dark?

"I'll tell you a secret, Marina. It was some blind children who taught me how to be brave. They can't see, so if they had never discovered the secret of how not to be afraid of the dark, they would have been forever frightened".
"It's true!" said Marina, intrigued, "Can you tell me that secret?"
"Of course! The secret is to change your eyes. Since blind children can't see, their hands are their eyes. All you have to do to conquer your fear is what they do. Shut the eyes of your face and open the eyes of your hands. Let's make a deal: tonight, when you go to bed and put out the light if anything makes you afraid, close your eyes, carefully get out of bed, and try to see what it is that's making you scared. But do it using your hands as eyes... and tomorrow tell me how you're getting on with the fear".

Marina accepted, but she was rather worried. She knew she would need to be brave to close her eyes and go and touch whatever it was that was frightening her, but she was willing to try because she was already too old for this. When her parents took her to bed, she herself put out the light. After a little while, she felt afraid of one of the shadows in the bedroom. Following the advice of Aunt Valerie, she closed the eyes of her face and opened the eyes of her hands. And, summoning up all her courage, she went over to touch that **mysterious** shadow...

The next morning Marina came running into the kitchen, a big smile on her face, and a song on her lips. "The monster is so soft and smooth !..." she cried,
"It's my teddy bear!"

Which word is the most opposite in meaning to the word '**terrible**' used in the passage?

1. Bad
2. Expensive
3. Good
4. Cheap
5. None of the above

Correct Option **- 3**

Que. 2 Which word is the most similar in meaning to the word '**conquer**' used in the passage?

1. Loose
2. Give up

3. Win
4. Lose
5. None of the above

Correct Option **- 3**

Que. 3 What was the relation of Valarie with Marina?

1. Mother
2. Sister
3. Grand mother
4. Aunt
5. None of the above

Correct Option **- 4**

Que. 4 Why was marina extremely afraid of dark?

1. she was afraid of sleeping alone
2. because everything and every shadow appeared to her as the most terrible of monsters in the dark.
3. she was a courageous girl
4. she had bad dreams while she was sleeping.
5. None of the above

Correct Option **- 2**

Que. 5 What was Marina's Aunt secret, how she became so brave?

1. It was some blind children who taught her to be brave
2. she learned karate and martial arts.
3. she did physical training to become brave.
4. she read books on how to become brave.
5. None of these.

Correct Option **- 1**

Que. 6 **Find the part of the given sentence that has an error in it. If there is no error, choose "No error'.**
One of the plant (1)/ in the garden (2)/ is missing. (3)/ No error (4)

1. No error
2. One of the plant
3. in the garden
4. is missing
5. Not Attempted

Correct Option **- 2**

Que. 7 **Find the part of the given sentence that has an error in it. If there is no error, choose 'No error'.**
My boss insisted (1)/on farther improvement (2)/in the system. (3)/ No error (4)

1. My boss insisted

AEC PLUS POWERED BY Advance Engineering Classes

2. on farther improvement
3. No error
4. in the system.
5. Not Attempted

Correct Option **- 2**

Que. 8 **Directions: The following sentence has been split into five segments. Identify the segment that contains a grammatical error.**

If you will **(A)/** eat the chocolate **(B)/** that is in the fridge, **(C)/** you'll sleep **(D)/** outside with the dog **(E)/**.

1. A
2. B
3. C
4. D
5. E

Correct Option **- 1**

Que. 9 **In this question, a sentence has been divided into four parts (A), (B), (C) and (D). Read the sentence to find out whether there is any grammatical error in it. The error if any, will be in one part of the sentence. Mark that part as your answer. If there is no error, the answer is 'No error'. Ignore the error of punctuation if any.**

He and his twin Ravi (A)/ are elder than (B)/ their brother (C)/ by two years. (D) No error (E)

1. A
2. B
3. C
4. D
5. E

Correct Option **- 2**

Que. 10 **In this question, a sentence has been divided into four parts (A), (B), (C) and (D). Read the sentence to find out whether there is any grammatical error in it. The error if any, will be in one part of the sentence. Mark that part as your answer. If there is no error, the answer is 'No error'. Ignore the error of punctuation if any.**

They, we and you (A)/ will leave for (B)/ the overseas trip (C)/ for a fortnight, tomorrow. (D)/ No error (E)

1. A
2. B
3. C
4. D
5. E

Correct Option **- 1**

Que. 11 **The question below contains five scattered segments of a sentence. Indicate the sequence which correctly assembles the segments and completes the sentence.**

A. when Sweden defender

AEC PLUS POWERED BY Advance Engineering Classes

B. in the 98th minute

C. Marcus Danielson was sent off

D. the momentum shifted in extra time

E. for a red card

1. DCABE
2. DACBE
3. DACEB
4. ABDCE
5. None of the above

Correct Option **- 2**

Que. 12 **The question below contains five scattered segments of a sentence. Indicate the sequence which correctly assembles the segments and completes the sentence.**

A. for their unhealthy choices

B. while most of us would never think

C. it comes to pointing out healthy ones

D. people can be oddly critical when

E. of saying something to someone

1. BEACD
2. BDCEA
3. BEADC
4. ABDEC
5. None of the above

Correct Option **- 3**

Que. 13 **The question below contains five scattered segments of a sentence. Indicate the sequence which correctly assembles the segments and completes the sentence.**

A. and a mouthful of blood

B. drenched as if I

C. I landed with a face full of dirt

D. had just gone swimming

E. heart on fire, trembling like a new-born in the cold

1. CAEBD
2. CAEDB
3. CABDE
4. CABED
5. None of the above

Correct Option **- 1**

Que. 14 **The question below contains five scattered segments of a sentence. Indicate the sequence which correctly assembles the segments and completes the sentence.**

A. but the ramped-up vaccine

AEC PLUS POWERED BY Advance Engineering Classes

B. new administration is

C. sending hopeful signals

D. program under the

E. demand for the vaccine is at its peak

1. EADCB
2. BACDE
3. EADBC
4. EABCD
5. None of the above

Correct Option **- 3**

Que. 15 **Direction: Rearrange the following parts of a sentence labeled as PQRS to make a meaningful sentence.**

P. leave no regret are

Q. gained over ignorance

R. the only victories which

S. those which are

1. QRSP
2. SRQP
3. RPSQ
4. PQSR
5. Not attempted

Correct Option **- 3**

Que. 16 **In the following question, four words are given in bold, of which one word is misspelled. Find the misspelled word.**

Meanwhile, cases of Omicron **climbed** to 33 after a fully **vacinated** person who travelled to Zimbabwe and South Africa before coming to Delhi tested **positive** for the new strain in the **national** capital on Saturday.

1. climbed
2. vacinated
3. positive
4. national
5. no error

Correct Option **- 2**

Que. 17 **In the following sentence, four words are given in bold out of which one word is misspelled. Find the misspelled word.**

I'm **saddenned(A)** by the prospect of never **witnessing(B)** the all-consuming joy and **happiness(C) t**hat my parents **complain(D)** of.

1. B
2. D
3. A
4. C

AEC PLUS POWERED BY Advance Engineering Classes

5. None of the above

Correct Option **- 3**

Que. 18 **In the following sentence, four words are given in bold out of which one word is misspelled. Find the misspelled word.**

Phil and Dave were **raring((A)** to get off to the **mountains(B)**; they packed up their **ski(C)** gear and climbed into the van with **elacrity(D)**.

1. A
2. B
3. C
4. D
5. No error

Correct Option **- 4**

Que. 19 **In the following sentence, four words are given in bold out of which one word is misspelled. Find the misspelled word.**

The **liability(A)** to **contribute(B)** is **incoate(C)** only when the **sacrifice(D)** has been made.

1. A
2. C
3. B
4. D
5. No Error

Correct Option **- 2**

Que. 20 **Directions: In the following sentence, five words are given in bold, out of which one word is misspelled. Find the misspelled word.**

The growing Chinese **presense(A)** means that India cannot **afford(B)** to let issues **linger(C)** but reach out **actively(D)** to find a **resolution(E)**.

1. A
2. B
3. C
4. D
5. E

Correct Option **- 1**

Que. 21 **Directions: Select the most appropriate word to fill in the blank.**

Her first _____ was not to believe any of it, to reject it all.

1. instinct
2. abstain
3. inability
4. attitude
5. distaste

Correct Option **- 1**

AEC PLUS POWERED BY Advance Engineering Classes

Que. 22 **Directions: Select the most appropriate word to fill in the blank.**

Gopinath is a Brahmin but didn't express any_____with the portrayal of being anti-caste.

1. emergence
2. manifestation
3. issue
4. development
5. materialising

Correct Option **- 3**

Que. 23 **Directions: Select the most appropriate word to fill in the blank.**

The Sanskrit prayer song Sri Venkatesa Suprabhatham is the _____ of most middle-class religious Hindu households of southern India.

1. curability
2. hallmark
3. originality
4. medallion
5. stamp

Correct Option **- 2**

Que. 24 **Directions: Select the most appropriate word to fill in the blank.**

She didn't appear to comment on the film in a judgmental way, but more as a _____ observation.

1. critical
2. factual
3. fussy
4. merciless
5. harsh

Correct Option **- 2**

Que. 25 **Directions: Select the most appropriate word to fill in the blank.**

Socialism is a political _____ that continues to cause much ideological and political confusion in India.

1. Legacy
2. Estate
3. Device
4. Capital
5. Fortune

Correct Option **- 1**

Que. 26 **Directions:** Study the information carefully and answer the following questions:

Varun starts walking from point A in south direction and walks 10 m to reach at point B. From point B he takes a right turn and walks 12 m to reach at point C. Then he walks 5 m from point C in north direction to

AEC PLUS POWERED BY Advance Engineering Classes

reach point D. From here he turns right and walk 24 m to reach at point E. From point E he turns left and walk 10 m to reach point W. From point W he walks towards east and walks 8 m to reach at point G.

What is the shortest distance and direction of point B with respect of point E?

1. 15 m, North
2. 13 m, South-west
3. 13 m, North-west
4. 20 m, East
5. Non of these

Correct Option **- 2**

Que. 27 If Z is the mid point of D and E then what is the distance of Z and A?

1. 3 m
2. 4 m
3. 5 m
4. 2 m
5. Can not determined.

Correct Option **- 3**

Que. 28 What is the shortest distance between A and D?

1. 3 m
2. 13 m
3. 20 m
4. 25 m
5. 12 m

Correct Option **- 2**

Que. 29 What is the direction of point G with respect to C?

1. North - east
2. South - east
3. South - west
4. East
5. West

Correct Option **- 1**

Que. 30 **Directions:** Study the following information carefully and answer the questions following it.

Ten persons are sitting in two parallel rows. Each row contains five persons in such a way that there is equal distance between adjacent persons. In row 1, Tiru, Mala, Devas, Karishma, and Abdul are seated and all of them are facing North. In row 2, Ali, Mohammad, Prashant, Kishore, and Sai are seated and are facing the South direction but not necessarily in the same order.

Kishore faces the person who sits to the immediate left of Tiru. Abdul sits third to the left of Karishma. Mala and Mohammad are facing each other. Sai and Prashant are not sitting at the extreme ends. Ali sits second to the left

AEC PLUS POWERED BY Advance Engineering Classes

of Kishore. Ali is not a neighbor of Sai and Kishore. Karishma is sitting at the extreme end. Ali sits third to the left of Sai. Devas sit immediately to the left of Tiru.

How many persons are sitting to the right of Ali?

1. 1
2. 2
3. 3
4. 4
5. 5

Correct Option **- 4**

Que. 31 Which among the following statements is/are true?

1. Devas sit second to the left of Tiru
2. Karishma sits immediate right of Tiru
3. Ali sits immediate right of Prashant
4. Mohammad sits third to the right of Kishore
5. Sai is not an immediate neighbor of Mohammad

Correct Option **- 2**

Que. 32 How many persons are sitting between Mala and Karishma?

1. 1
2. 2
3. 3
4. 4
5. None of these

Correct Option **- 3**

Que. 33 Who is sitting opposite to Devas?

1. Ali
2. Kishore
3. Sai
4. Mala
5. Prashant

Correct Option **- 2**

Que. 34 Who is sitting immediately to the right of Mala?

1. Abdul
2. Prashant
3. Ali

AEC PLUS POWERED BY Advance Engineering Classes

4. Devas
5. Tiru

Correct Option - **1**

Que. 35 In the given word 'SUBTITLE' if the vowels are changed to the next letter and the consonants are changed to the previous letters as per the alphabetical series, and alphabets are arranged in alphabetical order from left to right then which letter would be 4th to the right of 3rd letter from the left end?

1. R
2. V
3. S
4. K
5. F

Correct Option - **3**

Que. 36 How many such pairs of digits are there in the number '250853908', each of which has as many digits as between them in the number as are there in the general numerical order?

1. Two
2. One
3. Three
4. None
5. Four

Correct Option - **1**

Que. 37 **Direction:** Study the following information carefully to answer the given questions:

M O P 6 9 2 R Q A 4 E N U 1 G F 2 3 L T 1 S 5 H Y 4 D Z 6 I J 1

If all the vowels are dropped then which element will be eleventh from the right end?

1. S
2. E
3. T
4. 1
5. N

Correct Option - **4**

Que. 38 How many such consonants are there in the above arrangement which is immediately preceded by vowel and followed by a number?

1. 2
2. 1
3. 3
4. 5
5. 4

Correct Option - **1**

AEC PLUS POWERED BY Advance Engineering Classes

Que. 39 Which element is tenth to the left of eighteenth element from the right end?

1. Y
2. 9
3. Z
4. R
5. None of these

Correct Option **- 2**

Que. 40 What will be the product of the tenth element from the left and the seventh element from right?

1. 8
2. 4
3. 10
4. 20
5. 16

Correct Option **- 5**

Que. 41 **Direction:** Read the following information carefully and answer the questions that follow:

A certain number of persons are sitting in a row facing north. A is sitting second from one of the ends. Four persons are sitting between B and D. There are two persons sitting between A and B. D is sitting just left of C. F sits three places away to the right of B. E sits at the extreme right end of the row. G sits to the immediate right of B. Two persons are sitting between C and E.

How many persons are sitting in the row?

1. 12
2. 20
3. 14
4. 16
5. 18

Correct Option **- 3**

Que. 42 Who is sitting exactly between A and D?

1. B
2. G
3. F
4. C
5. E

Correct Option **- 2**

Que. 43 Who is sitting third to the left of E?

1. A
2. B
3. D

AECPLUS POWERED BY Advance Engineering classes

4. C
5. F

Correct Option - **4**

Que. 44 What is the position of B from the left end?

1. Third
2. Fourth
3. Sixth
4. Fifth
5. Seventh

Correct Option - **4**

Que. 45 How many persons are sitting between G and C?

1. Three
2. Two
3. Five
4. Six
5. Four

Correct Option - **5**

Que. 46 **Direction** : Read the following information carefully and answer the questions that follow:

There are eight people A, B, C, D, E, F, G, H born in 8 different months of year 2000 January, February, July, August, September, October, November and December (not necessarily in the same order).

B and F are born in that month which has 31 days. E is the eldest. H is not the youngest. C is born in that month which has least number of days. G is elder to D but younger to F. D is elder to only H and A. B is born before F.

In which month is G born?

1. January
2. February
3. September
4. October
5. December

Correct Option - **3**

Que. 47 How many people are elder to B?

1. one
2. three
3. two
4. None
5. five

Correct Option - **3**

AEC PLUS POWERED BY Advance Engineering Classes

Que. 48 Who is the youngest?

1. A
2. B
3. C
4. D
5. E

Correct Option - **1**

Que. 49 How many people are born after F?

1. 1
2. 2
3. 3
4. 4
5. 5

Correct Option - **4**

Que. 50 Which of the following is the pair of people born in 30 day month?

1. AB
2. CD
3. EF
4. GA
5. None of these

Correct Option - **5**

Que. 51 What will come in the place of the question mark '?' in the following question?

13 × 25% of 200 - 12 × 66.66% of 50 = ?

1. 200
2. 250
3. 230
4. 290
5. 260

Correct Option - **2**

Que. 52 What will come in place of question mark '?' in the following question?

$[(130)^2 \div 25 \times 75] \div 30 = ? + 1500$

1. 180
2. 190
3. 220
4. 150
5. None of these

Correct Option - **2**

AEC PLUS POWERED BY Advance Engineering Classes

Que. 53 What should come in the place of the question mark '?' in the following question?

$427 - 11^2 + (32)^{2/5} + (9)^{3/2} – 35 \times 4 = ?$

1. 164
2. 150
3. 197
4. 100
5. None of these

Correct Option **- 3**

Que. 54 What will come in the place of the question mark '?' in the following question?

$(3/5) \times (18/15) \div (9/5) + 60\%$ of $20 = ?$

1. 58/5
2. 41/3
3. 62/5
4. 55/7
5. None of these

Correct Option **- 3**

Que. 55 What should come in place of question mark (?) in the following question?

$24 \times 26 + 154 \times 146 – 384 \div 12 = ?$

1. 22844
2. 23484
3. 23076
4. 20376
5. None of these

Correct Option **- 3**

Que. 56 Containers I and II have milk and water in the ratio of 4 : 5 and 8 : 3 respectively. In what ratio Container I and Container II should be mixed to get a new mixture in which milk and water are in the ratio of 16 : 13?

1. 12 : 25
2. 23 : 11
3. 28 : 13
4. 18 : 11
5. Answer not known

Correct Option **- 4**

Que. 57 A and B together can complete $3/4^{th}$ of total work in 9 days. In the same time, A can complete the $3/5^{th}$ of total work. Find out the time taken by B to complete the full work if he works alone.

1. 60 days
2. 20 days

AEC PLUS POWERED BY Advance Engineering Classes

3. 45 days
4. 50 days
5. None of the above

Correct Option - **1**

Que. 58 Due to decrease of 25% in the price of orange, Ram able to buy 10 more orange for Rs.200. Find initial number of oranges he bought and pay what amount for per piece of orange after decrease price.

1. 35 pieces, 5 Rs./piece
2. 40 pieces, 5 Rs./piece
3. 30 pieces, 6.66 Rs./piece
4. 40 pieces, 6.66 Rs./piece
5. 30 pieces, 5 Rs./piece

Correct Option - **5**

Que. 59 6 years ago Mohan was thrice the age of his brother Rohan. In 10 years Mohan will be twice the age of His brother. Find the ratio of the ages of Rohan and Mohan 25 years from now.

1. 45 : 67
2. 47 : 79
3. 38 : 77
4. 41 : 79
5. 34 : 67

Correct Option - **2**

Que. 60 The average of 4 numbers is 17. The first number is thrice the second number, second number is 1/4 times of the third number and fourth number is 4. Find the second and third number.

1. 8 and 32
2. 4 and 16
3. 12 and 48
4. 7 and 28
5. 5 and 20

Correct Option - **1**

Que. 61 What should come in place of the question mark '?' in the following number series?

28, 284, 412, (?), 508, 524

1. 446
2. 376
3. 476
4. 436
5. None of these

Correct Option - **3**

Que. 62 What will come in the place of the question mark? In the following number series?

AEC PLUS POWERED BY Advance Engineering Classes

15, 15, 22, 48, 111, ?

1. 235
2. 232
3. 228
4. 238
5. 240

Correct Option - **1**

Que. 63 What should come in place of question mark '?' in the following number series?
3, 6, ?, 18, 27, 38

1. 31
2. 11
3. 21
4. 26
5. 1

Correct Option - **2**

Que. 64 What should come in place of the question mark '?' in the following number series?
4, 9, 16, 35, 66, 137, (?)

1. 208
2. 388
3. 268
4. 288
5. None of these

Correct Option - **3**

Que. 65 What should come in place of the question mark '?' in the following number series?
45, 49, 40, 56, 31, ?

1. 67
2. 57
3. 37
4. 31
5. None of these

Correct Option - **1**

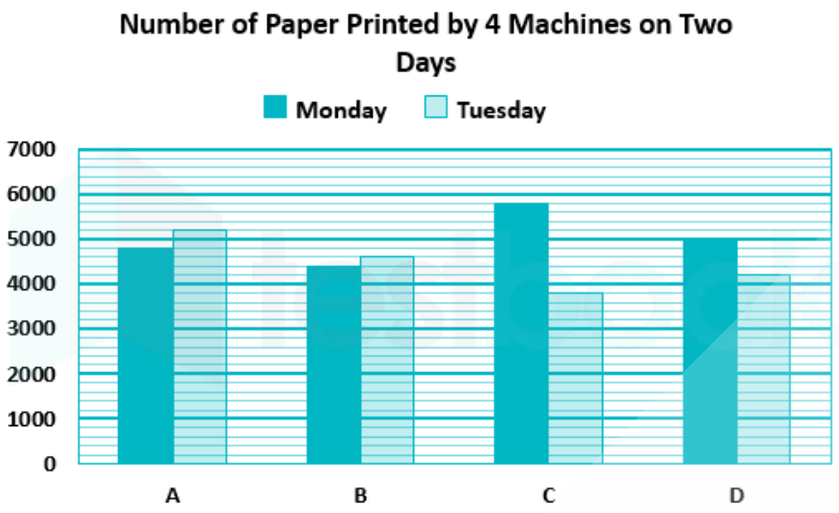

Que. 66 **Directions:** Study the following bar graph carefully to answer the following questions.
The bar graph shows the number of paper printed by different machines on Monday and Tuesday

AEC PLUS POWERED BY Advance Engineering Classes

Find the total numbers of papers printed on Monday.

1. 18,000
2. 20,000
3. 21,000
4. 19,000
5. 22,000

Correct Option - **2**

Que. 67 Find the ratio between the total number of papers printed by machine A and machine D on given days.

1. 23 : 25
2. 25 : 23
3. 55 : 48
4. 48 : 55
5. 24 : 23

Correct Option - **2**

Que. 68 Find the difference between the total number of papers printed by machine B and machine C on given days.

1. 500
2. 700
3. 800
4. 600
5. 300

Correct Option - **4**

Que. 69 Number of papers printed by D on Tuesday is what percent less than number of papers printed by A on Monday?

1. 12.5%
2. 16.66%

3. 8.33%
4. 8.25%
5. 6.25%

Correct Option **- 1**

Que. 70 Find the average of the total number of papers printed on Tuesday.

1. 4425
2. 4375
3. 4450
4. 4280
5. 4190

Correct Option **- 3**

Que. 71 The number of papers printed by machine B on Monday is what percent less than that of machine D on Monday?

1. 14%
2. 15%
3. 12%
4. 18%
5. 10%

Correct Option **- 3**

Que. 72 **Direction:** A college in Aligarh consists of 800 students and 120 staff members. 65% of the staff members are professors and the remaining are administrative officials. Out of the total students 45% are girls. 20% of the girls can speak only Hindi. The remaining girls can speak both Hindi and English. $3/4^{th}$ of the boys can speak only Hindi. The remaining boys can speak both Hindi and English. $2/3^{rd}$ of professors are males. $5/14^{th}$ of the administrative officials are females.

What is the difference between the number of boys (student) who can speak both Hindi and English and the number of girls (student) who can speak both Hindi and English?

1. 164
2. 178
3. 188
4. 174
5. None of these

Correct Option **- 2**

Que. 73 The total number of girl students is what percentage of the total number of staff members in the college?

1. 350%
2. 300%
3. 400%
4. 450%
5. None of these

AEC PLUS POWERED BY Advance Engineering Classes

Correct Option - **2**

Que. 74 Salary of a salesman is Rs. 7000 per month. Additionally, he is given a 5% commission on his sale and a 2% bonus on sale after Rs. 50000. If he earns Rs. 13700 in a month, find out the total sale.

1. 150000
2. 140000
3. 130000
4. 120000
5. 110000

Correct Option - **5**

Que. 75 A shopkeeper marked his items 20% above cost price. He sells 1/4th of items at a discount of 10% on marked price and 3/4th at a discount of 5% on the marked price. His gain/loss if he bought 100 items for Rs.10 each –

1. Rs. 125
2. Rs. 150
3. Rs. 200
4. Rs. 216
5. Rs. 190

Correct Option - **1**

Que. 76 Which of the following is a part of a leaf?

1. Stamen
2. Vein
3. Pistil
4. Sepal
5. None of the above

Correct Option - **2**

Que. 77 Which of the following is/are part of Human eye?

1. Cornea
2. Iris
3. Pupil
4. Retina
5. All of the above

Correct Option - **5**

Que. 78 Who scripted history as she won the Mrs World 2022 title after 21 years while representing India in the beauty pageant that took place in Las Vegas, in December 2022?

1. Sargam Koushal
2. Harnaaz Sandhu
3. Vartika Singh

AEC PLUS POWERED BY Advance Engineering Classes

4. Srishti Rana
5. None of the above

Correct Option - **1**

Que. 79 Which of the following won Golden Ball at the FIFA World Cup 2022?

1. Lionel Messi
2. Emi Martinez
3. Cristiano Ronaldo
4. Enzo Fernandez
5. None of the above

Correct Option - **1**

Que. 80 In which state is the Nalanda Mahavihara located?

1. Bihar
2. Uttar Pradesh
3. Chhattisgarh
4. Rajasthan
5. Gujarat

Correct Option - **1**

Que. 81 Which of the following is the highest peak of Eastern Ghats?

1. Kolaribetta
2. Annaimudi
3. Mahendragiri
4. Doddabetta
5. None of the above

Correct Option - **3**

Que. 82 In which year was the NITI Aayog formed?

1. 2015
2. 2012
3. 2017
4. 2018
5. 2014

Correct Option - **1**

Que. 83 In which year was the battle of Haldighati fought between Maharana Pratap and Akbar?

1. 1576
2. 1582
3. 1585
4. 1592

AEC PLUS POWERED BY Advance Engineering Classes

5. none of these

Correct Option - **1**

Que. 84 Who was the founder of the Slave dynasty?

1. Behram Shah
2. Giyasuddin Balban
3. Qutbuddin Aibak
4. Shamsuddin IItutmish
5. None of the above

Correct Option - **3**

Que. 85 The Champaran Satyagraha took place in the year _____.

1. 1915
2. 1910
3. 1912
4. 1917
5. 1920

Correct Option - **4**

Que. 86 Who has been appointed as the first chancellor of Gati Shakti University?

1. Gajendra Singh Shekhawat
2. Amit Shah
3. Smriti Irani
4. Ashwini Vaishnaw
5. None of the above

Correct Option - **4**

Que. 87 Who has been named as named as PETA India's 2022 'Person of the Year'?

1. Deepika Padukone
2. Anushka Sharma
3. Priyanka Chopra
4. Sushmita Sen
5. Sonakshi Sinha

Correct Option - **5**

Que. 88 Sukanya Samriddhi Yojana (SSY) is a part of the Beti Bachao, Beti Padhao Yojana and can be opened by the parents of a girl child below the age of _____.

1. 12
2. 15
3. 8
4. 10
5. 18

AEC PLUS POWERED BY Advance Engineering Classes

Correct Option - **4**

Que. 89 The brightest planet is _____.

1. Venus
2. Mars
3. Jupiter
4. Earth
5. None of the above

Correct Option - **1**

Que. 90 How many note printing presses are owned by RBI?

1. 4
2. 5
3. 6
4. 1
5. 2

Correct Option - **5**

Que. 91 Indian origin Leo Varadkar was elected as the Prime Minister of which of the following countries for the second time on 17 December 2022?

1. Ireland
2. Poland
3. France
4. Germany
5. None of the above

Correct Option - **1**

Que. 92 An example of inexhaustible natural resource is

1. gas
2. coal
3. water
4. wind
5. none of the above

Correct Option - **4**

Que. 93 Which of the following Prime Minister is was also an Ex Finance Minister of India?

1. Narendra Modi
2. Atal Bihari Vajpayee
3. P. V. Narasimha Rao
4. Charan Singh
5. Lal Bahadur Shastri

AEC PLUS POWERED BY Advance Engineering Classes

Correct Option - **4**

Que. 94 Which of the following are the two most common gases in the atmosphere?

1. Nitrogen and Oxygen
2. Carbon dioxide and Fluorine
3. Oxygen and Xenon
4. Nitrogen and Flourine
5. None of the above

Correct Option - **1**

Que. 95 Which Indian state has its maximum area under forest cover?

1. Kerala
2. Maharashtra
3. Uttar Pradesh
4. Madhya Pradesh
5. Rajasthan

Correct Option - **4**

Que. 96 The famous Patriotic song, which stirred the common people of their nationalism during the freedom movement,"Sare Jahan Se Acha Hindustan Hamara" was written by

1. Mirza Galib
2. Mohammad Iqbal
3. Rabindranath Tagore
4. Sadaat Hasan Manto
5. None of the above

Correct Option - **2**

Que. 97 Who was the father of Ashoka?

1. Chandragupta Maurya
2. Brihadratha
3. Bindusara
4. Kunala
5. None of the above

Correct Option - **3**

Que. 98 Amongst the following who was appointed as the first Director General of the Unique Identification Authority of India created in June, 2009 ?

1. Mr. Nandan Nilekani
2. Mr. Ashok Desai
3. Mr. Ram Sewak Sharma
4. Mr. Montek Singh Ahluwalia
5. None of the above

AEC PLUS POWERED BY Advance Engineering Classes

Correct Option - **1**

Que. 99 _____ is another name for the river Dakshin Ganga.

1. Indus
2. Godavari
3. Yamuna
4. Narmada
5. Tapi

Correct Option - **2**

Que. 100 Which of the following is the longest canal in India?

1. Buckingham canal
2. Sharda Canal
3. Indira Gandhi Canal
4. Upper Ganga Canal
5. None of the above

Correct Option - **3**

AEC PLUS POWERED BY Advance Engineering Classes